Comparing Distance/Time Graphs to Speed/Time Graphs

Name _____
Date _____
Period _____

Sketch an example of each of the labeled graphs below. Write a sentence that explains the difference between the Distance vs. Time graph and the Speed vs. Time graph.

Distance vs. Time	Objects Type of Motion	Speed vs. Time
Distance / Time	Object moving at a <u>constant speed</u>	Speed / Time
Distance / Time	Object <u>accelerating</u> (positive acceleration)	Speed / Time
Distance / Time	Object <u>Slowing down</u> (Negative acceleration)	Speed / Time

Distance vs. Time	Objects Type of Motion	Speed vs. Time
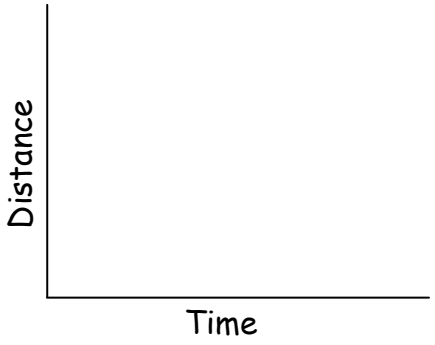	Object is <u>stopped</u>	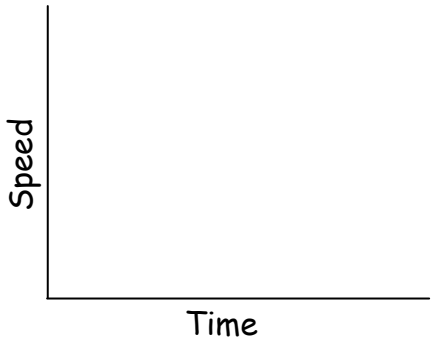

Read the graphs below and describe in a short sentence what the car is doing. Is the car accelerating, staying at a constant speed, slowing down, or stopped?

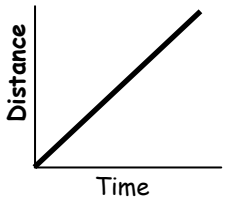	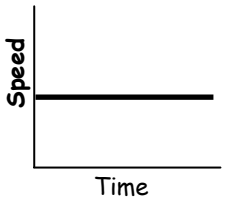	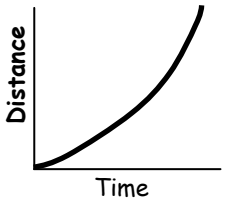	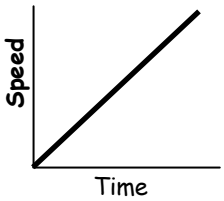
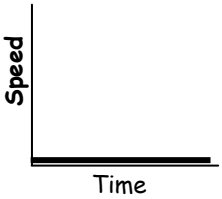	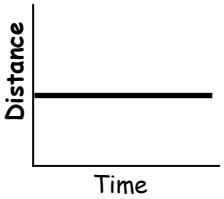	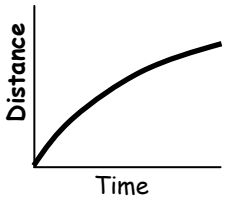	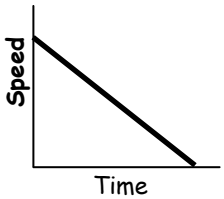
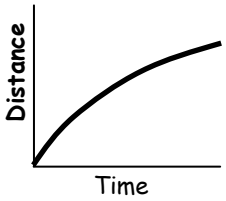	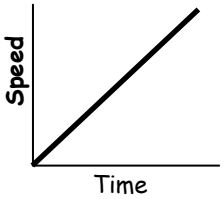	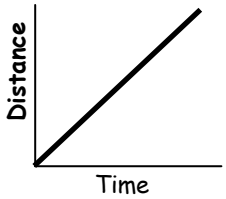	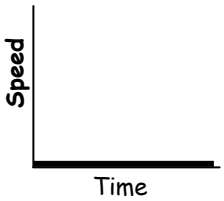
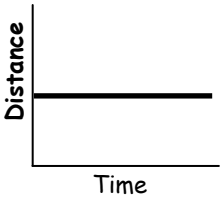	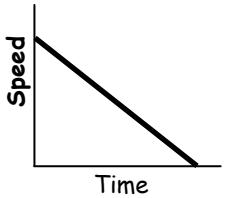	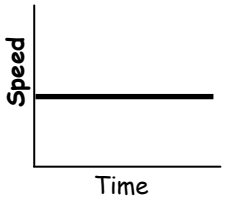	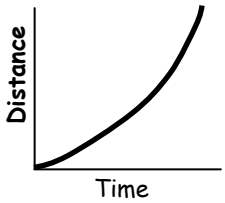